CLASS PLAYGROUND

Clock Hour Digital

Name _____ **Date** _____

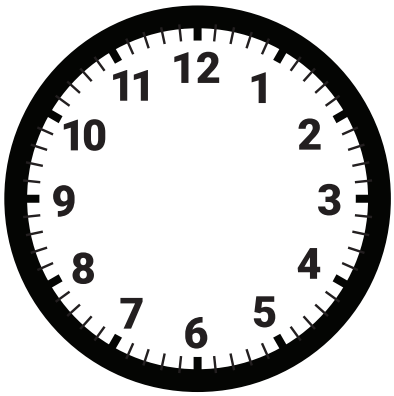

Read the time and draw the hands on the clock.

7:00

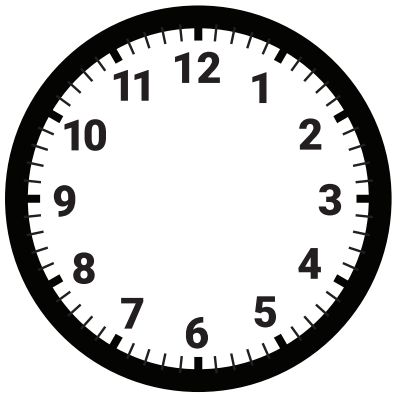

6:00

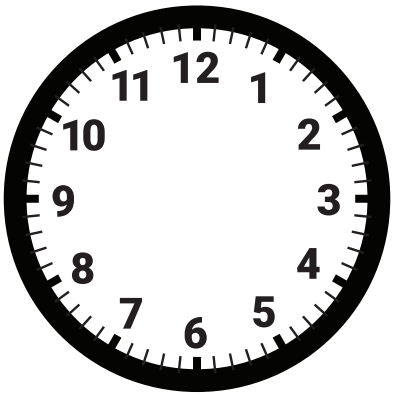

3:00

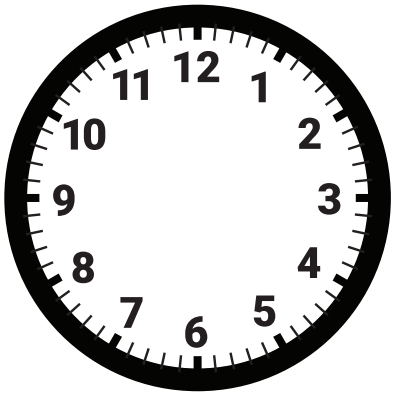

2:00

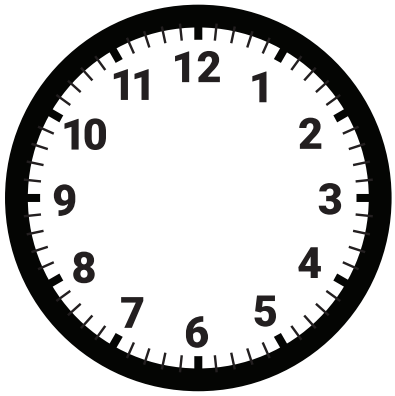

12:00

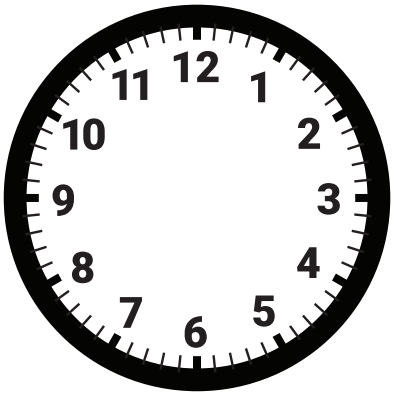

9:00

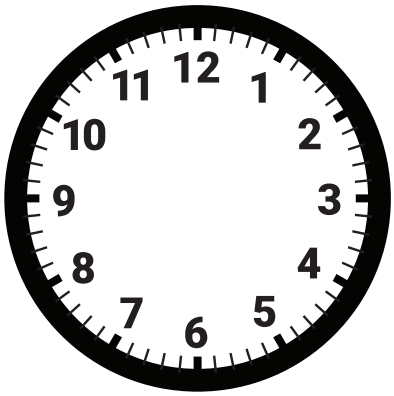

4:00

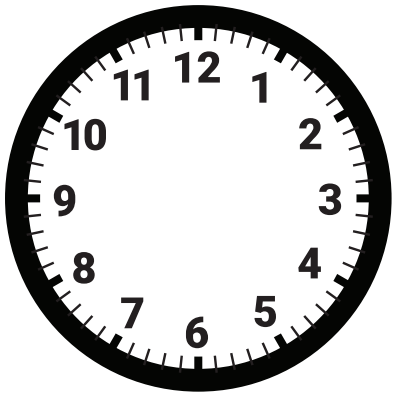

1:00

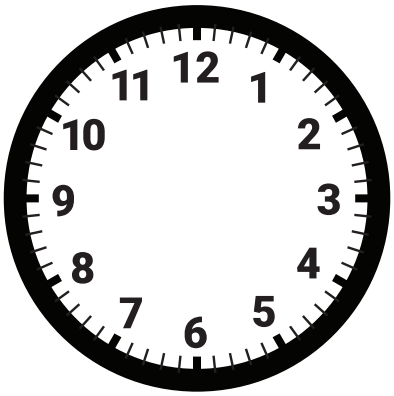

5:00