CLASS PLAYGROUND

Estimation

Name _____ **Date** _____

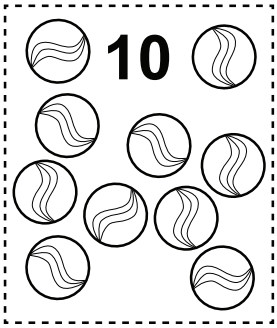

Estimate how many marbles are in each group.

Use this example of ten to help your estimate.

1.

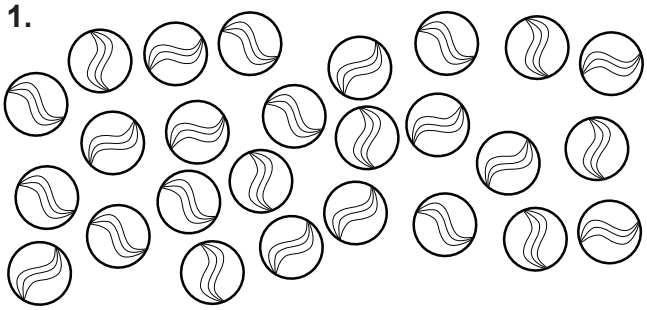

Estimation _____

2.

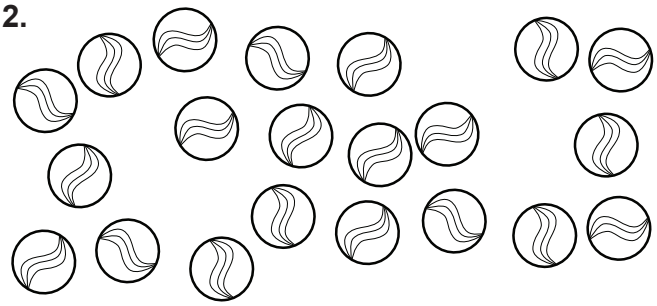

Estimation _____

3.

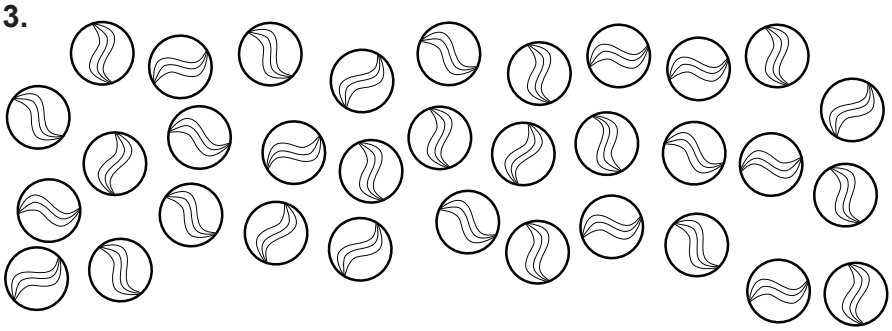

Estimation _____

4.

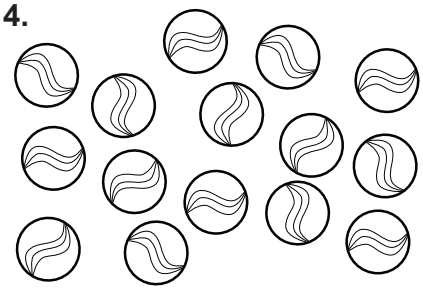

Estimation _____

5.

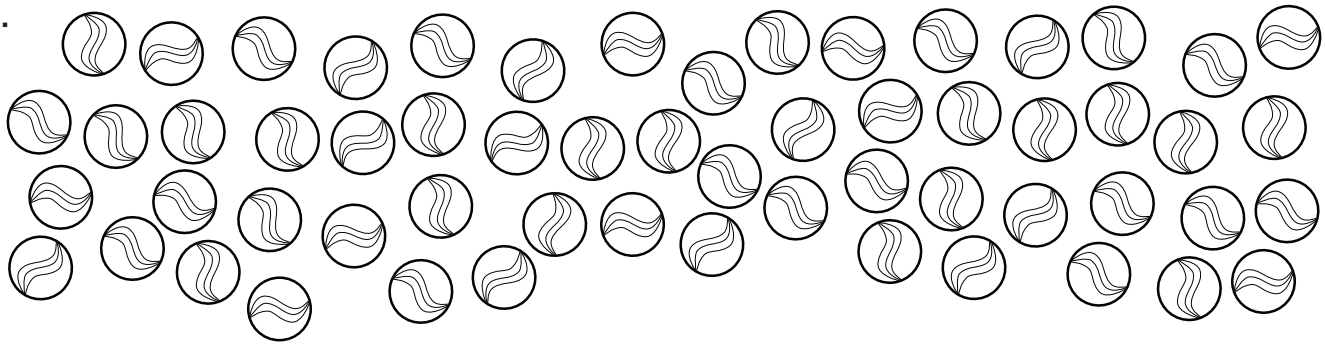

Estimation _____