



Name \_\_\_\_\_ Date \_\_\_\_\_

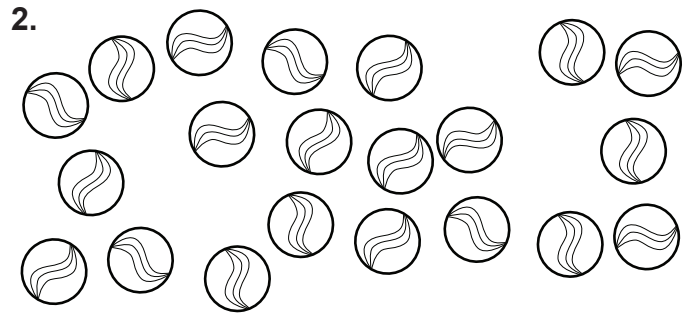
Estimate how many marbles are in each group.




Use this example of ten to help your estimate.




Estimation \_\_\_\_\_




Estimation \_\_\_\_\_



Estimation \_\_\_\_\_



Estimation \_\_\_\_\_



Estimation \_\_\_\_\_