CLASS PLAYGROUND

Five Frame Addition

Name _____ **Date** _____

Complete the addition sentence using the five frame.

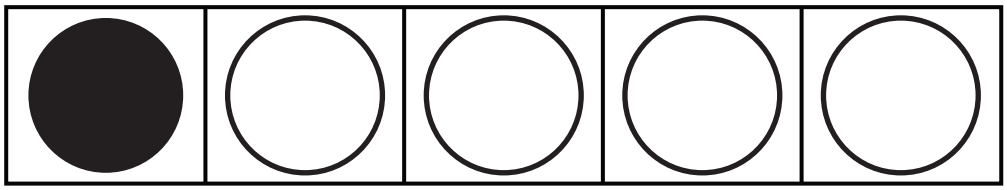

1 + ____ = 5

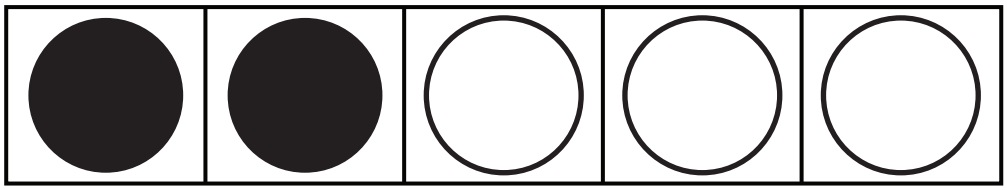

2 + ____ = 5

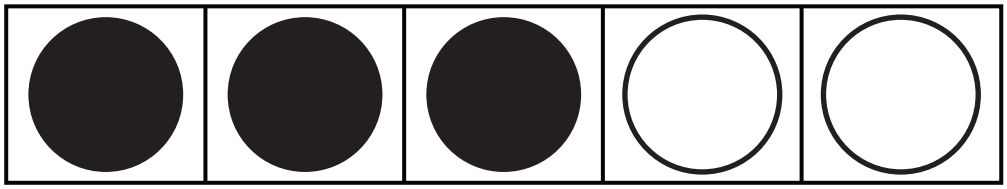

3 + ____ = 5

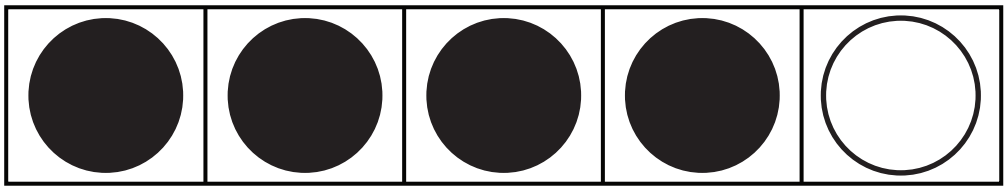

4 + ____ = 5

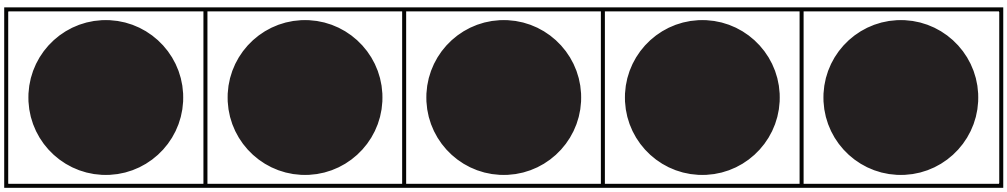

5 + ____ = 5