Representing

FRACTIONS

NUMBER LINE

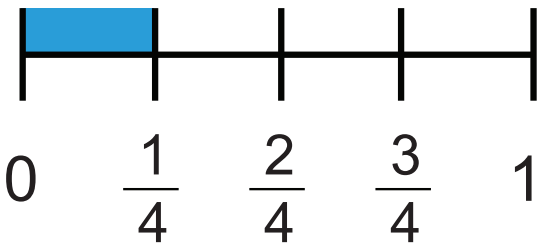

PART OF A GROUP

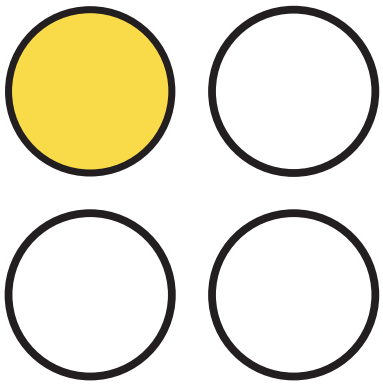

$$\frac{1}{4}$$

FRACTION CIRCLE

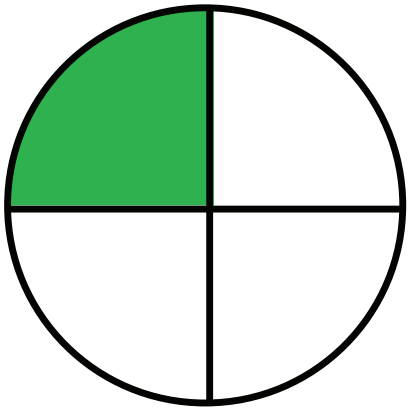

FRACTION BAR

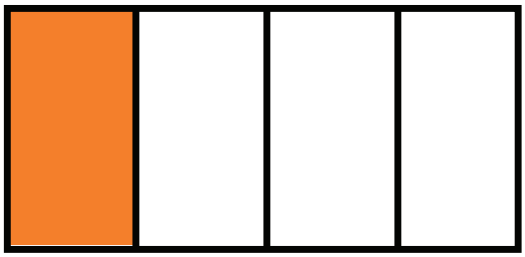

© CLASS PLAYGROUND