PERIMETER

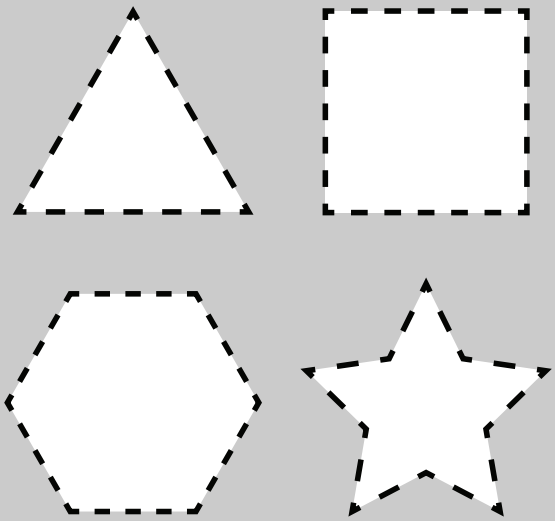

THE DISTANCE AROUND THE EDGE OF A SHAPE

Add the length of each of its sides

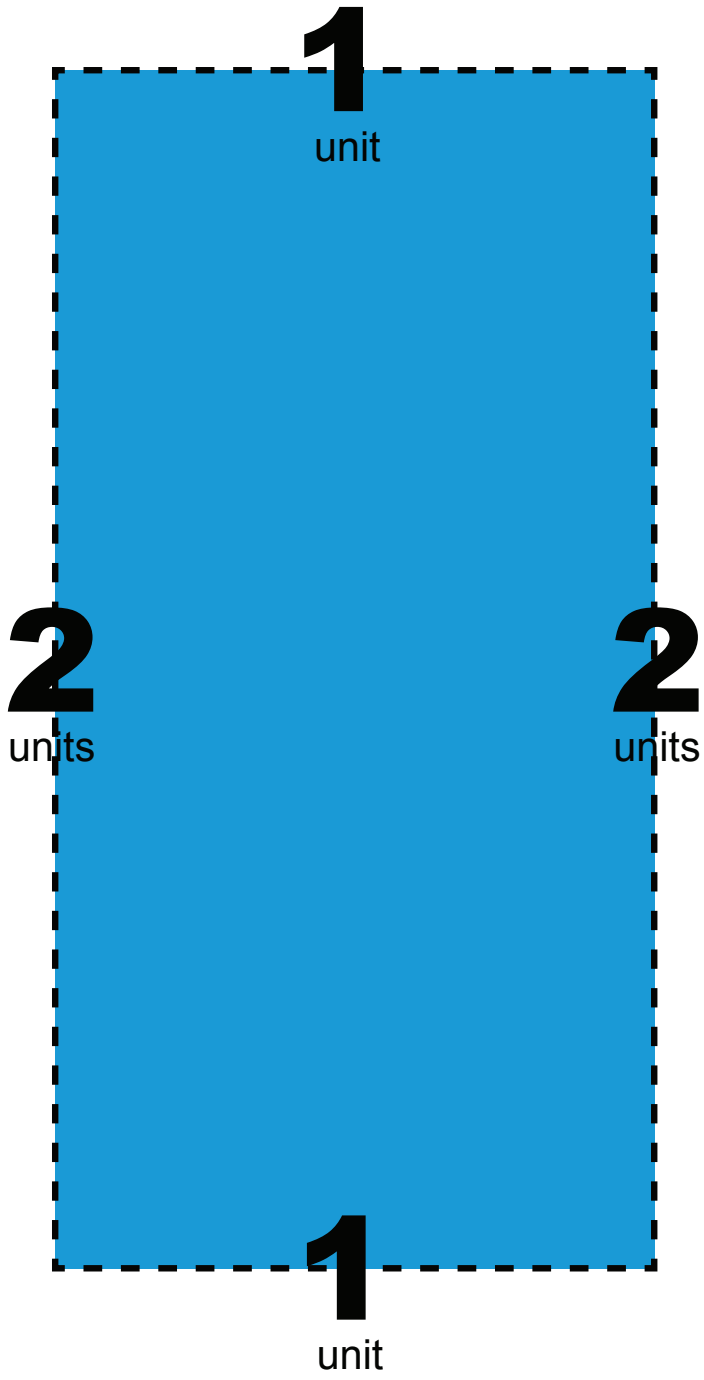

CLASS PLAYGROUND

2+2+1+1= 6 units