CLASS PLAYGROUND

# Perimeter Shape

**Name** _____ **Date** _____

What is the perimeter of the grey shape? Each square side is one unit.

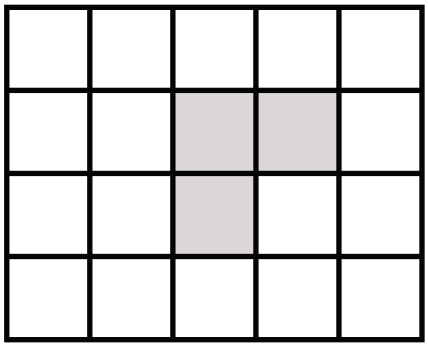

_____ **units**

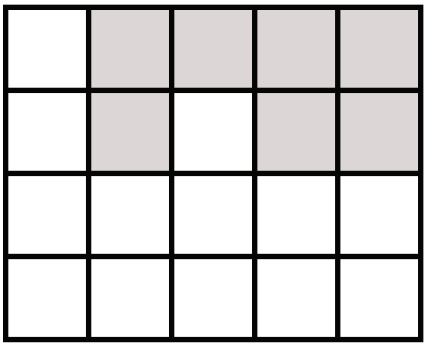

_____ **units**

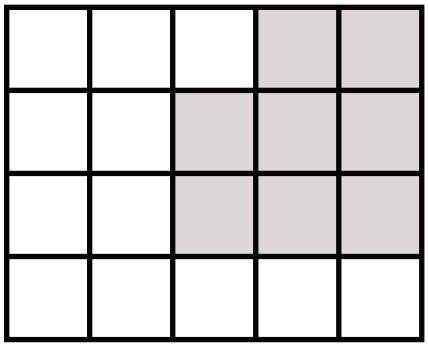

_____ **units**

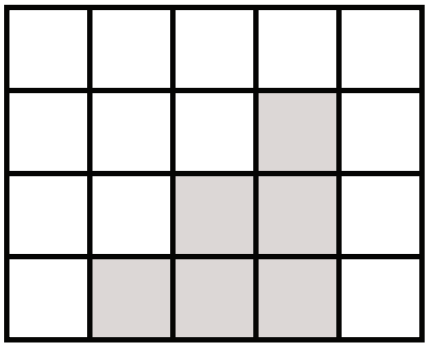

_____ **units**

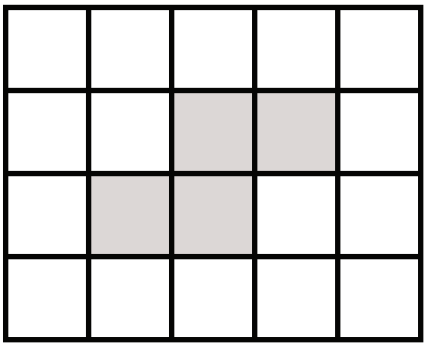

_____ **units**

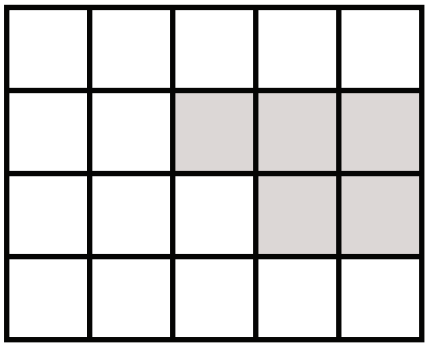

_____ **units**

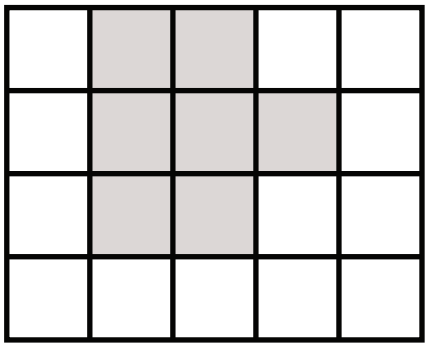

_____ **units**

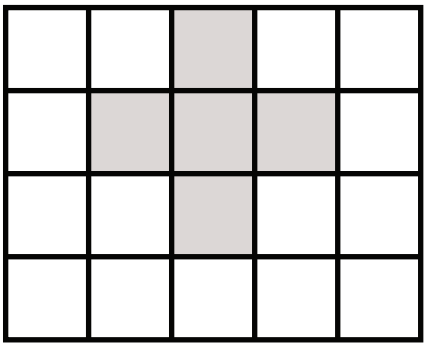

_____ **units**

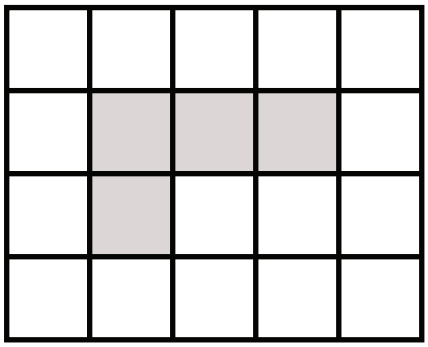

_____ **units**