CLASS PLAYGROUND

Perimeter Shape

Name _____ **Date** _____

What is the perimeter of the grey shape? Each square side is one unit.

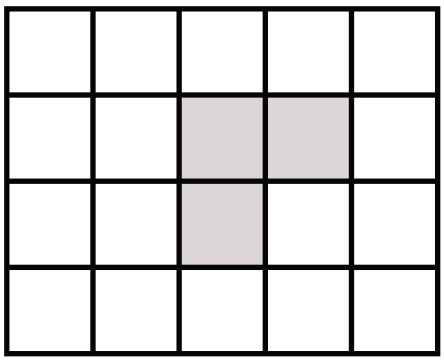

_____ **units**

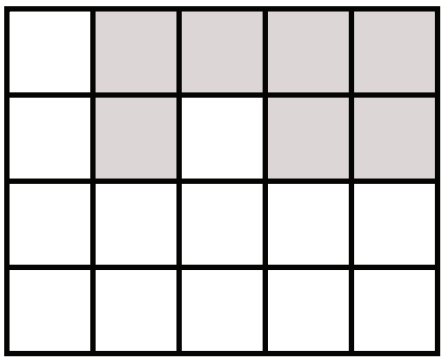

_____ **units**

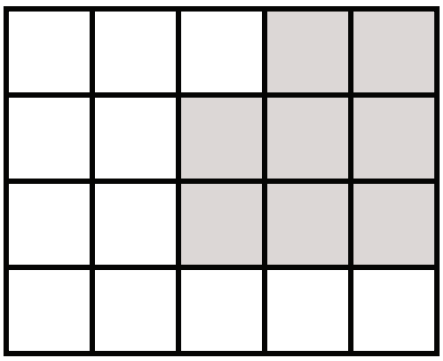

_____ **units**

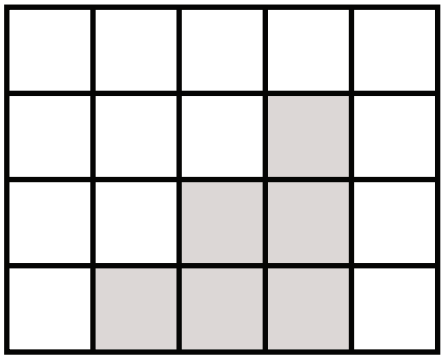

_____ **units**

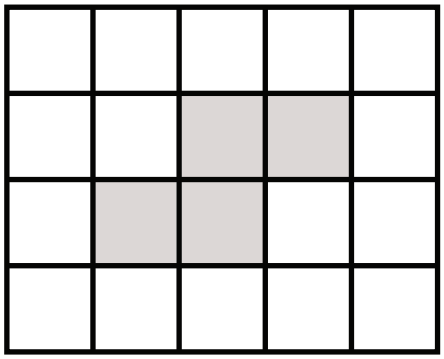

_____ **units**

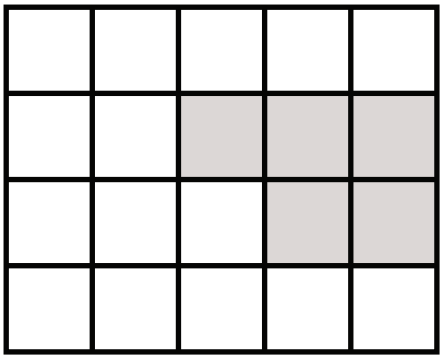

_____ **units**

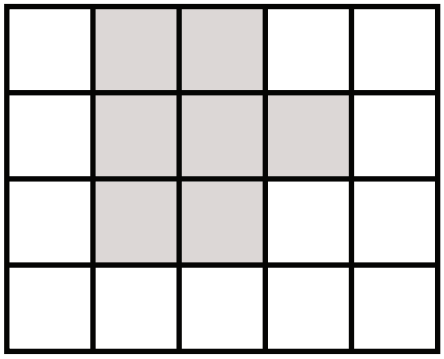

_____ **units**

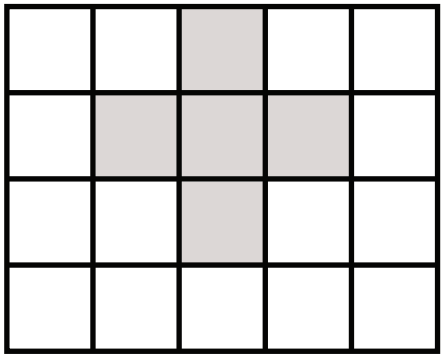

_____ **units**

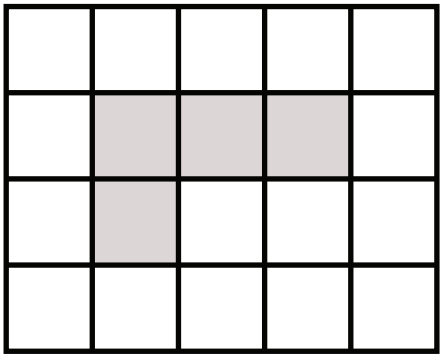

_____ **units**